Mesures

Les masses

1- Je colorie la bonne réponse.

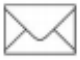 **g** kg	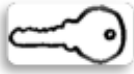 **g** kg	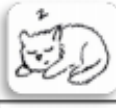 **g** **kg**
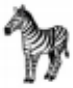 g **kg**	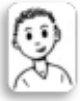 g **kg**	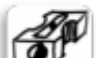 **g** kg

2-

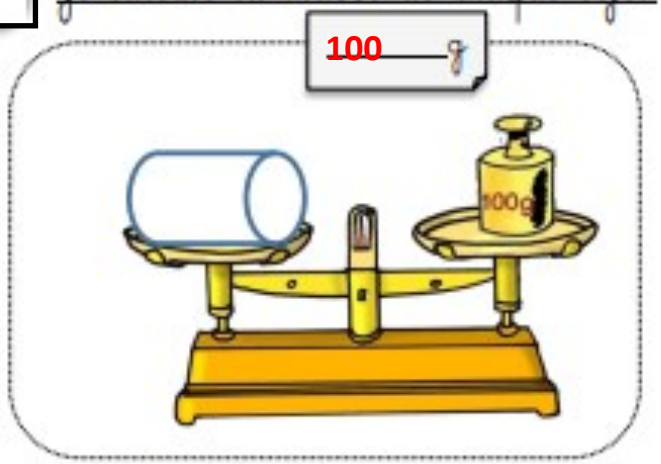

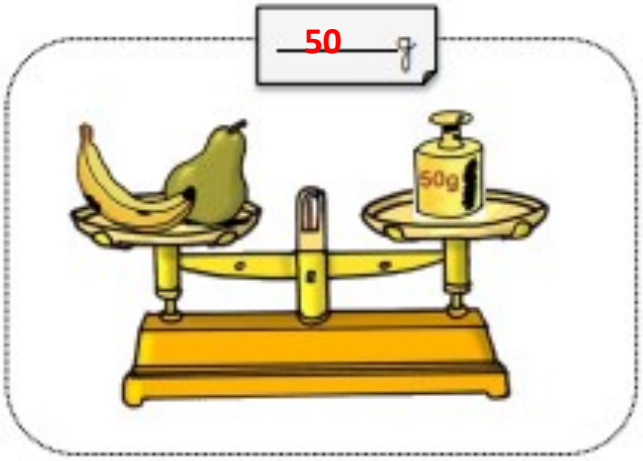

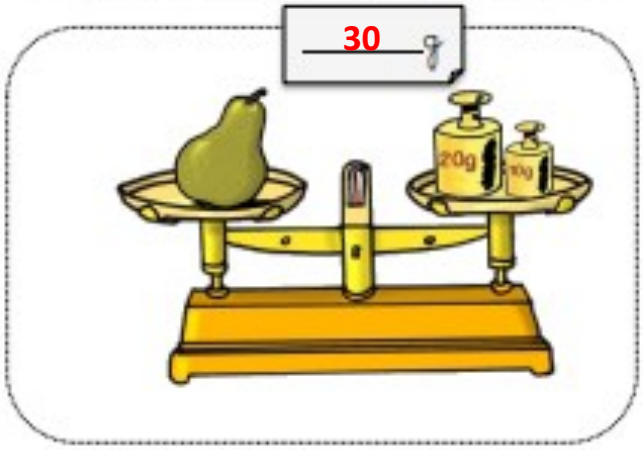

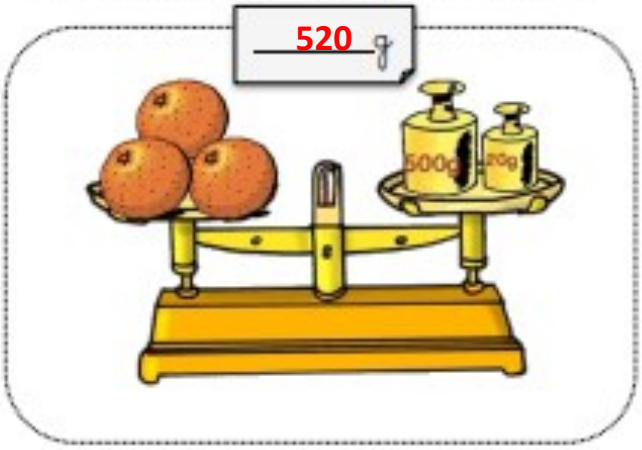

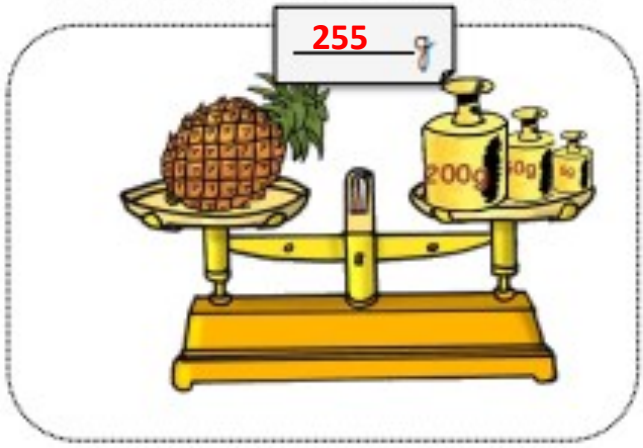

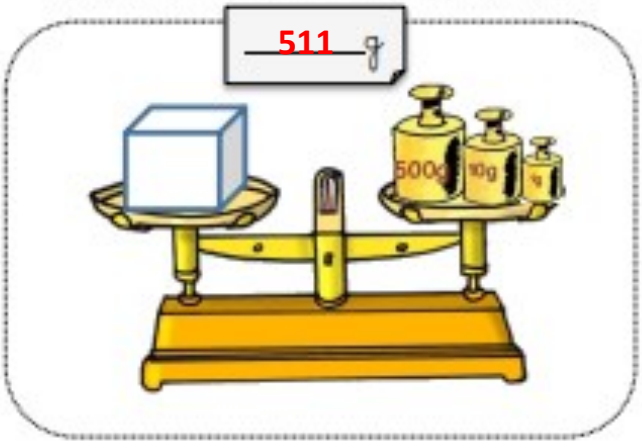

Je calcule la masse de chaque objet.